Name_____

GRAB & GRAPH PATTERN BLOCKS

Grab a handful of pattern blocks, sort them, tally, then graph.

Tally

total	total	total	total	total	total

Make a graph.

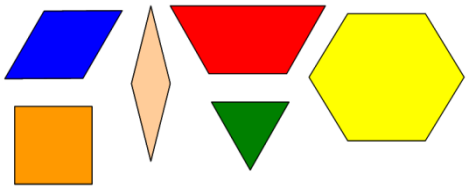

12						
11						
10						
9						
8						
7						
6						
5						
4						
3						
2						
1						
0						

Answer the questions.

1. Which one is the least?

_____

2. Which one is the greatest?

_____

3. What is the total of △ and ⏢ together?

_____

4. What is the total of □ and ⬡ together?

_____

5. Are any of them equal?

_____

6. How many pattern blocks did you grab all together?

_____

ShereeRae 2011